ABOUT THE FREE RESOURCE!

This set of 28 math task cards for grades 4-5 is perfect for the day after Halloween.

These task cards can be used for:

- Around the Room Math
- Math Centers or Stations
- Scoot

Math Skills Include:

- Finding half of a number
- Finding a number that is half of a given amount
- Subtracting decimals in the form of money
- Multiplication
- Division

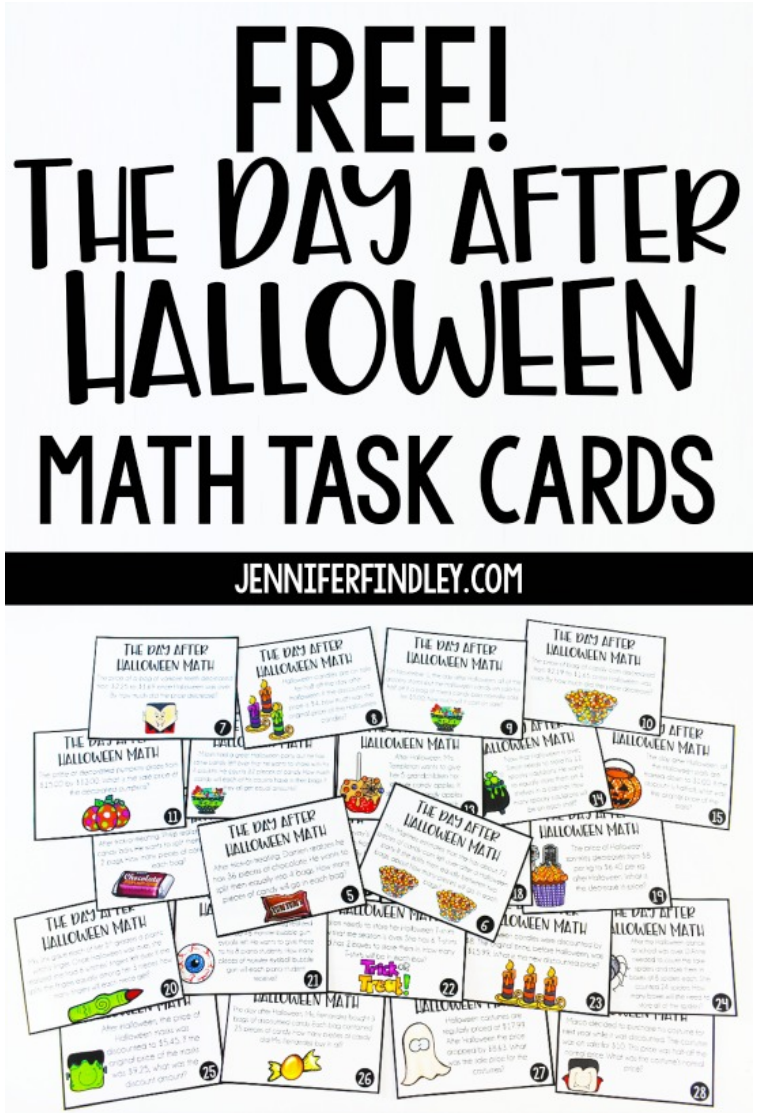

CLICK HERE OR ON THE IMAGE SHOWN TO READ THE BLOG POST ABOUT THIS FREE RESOURCE.

THE DAY AFTER HALLOWEEN MATH

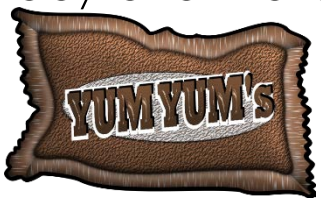

A bag of candy normally sells for $4. The day after Halloween, the price is half off the normal price. What is the price of the candy the day after Halloween?

1

©Jennifer Findley www.JenniferFindley.com

THE DAY AFTER HALLOWEEN MATH

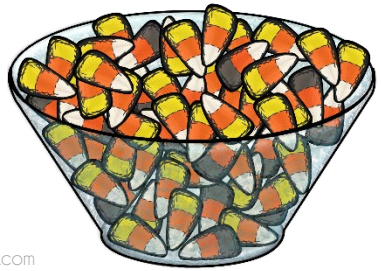

The price of bag of candy corn decreased from $2.19 to $1.65 once Halloween was over. By how much did the price decrease?

2

©Jennifer Findley www.JenniferFindley.com

THE DAY AFTER HALLOWEEN MATH

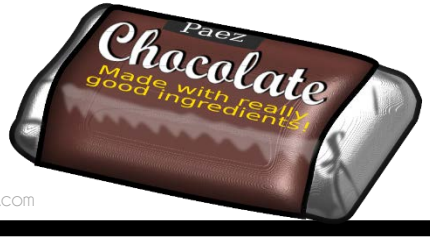

A mixed bag of chocolate is regularly priced at $7.99. After Halloween, the price drops by $2.63. What is the sale price for the bag of chocolate?

3

©Jennifer Findley www.JenniferFindley.com

THE DAY AFTER HALLOWEEN MATH

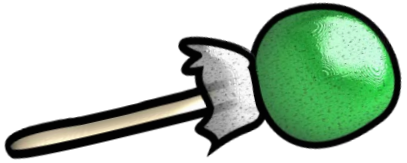

A bag of lollipops is $3 the day after Halloween. This price is half off the normal price. What is the normal price for the bag of lollipops?

4

©Jennifer Findley www.JenniferFindley.com

THE DAY AFTER HALLOWEEN MATH

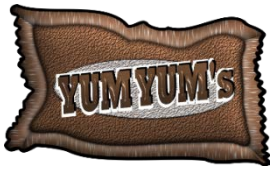

After trick-or-treating, Damien realizes he has 36 pieces of chocolate. He wants to split them equally into 4 bags. How many pieces of candy will go in each bag?

5

©Jennifer Findley www.JenniferFindley.com

THE DAY AFTER HALLOWEEN MATH

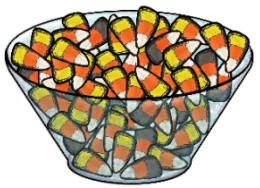

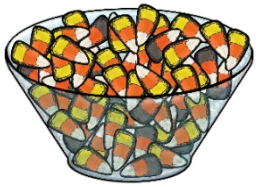

Mrs. Martinez estimates that she has about 72 pieces of candy corn left over after a Halloween party. If she splits them equally between two bags, about how many pieces will go in each bags?

6

©Jennifer Findley www.JenniferFindley.com

THE DAY AFTER HALLOWEEN MATH

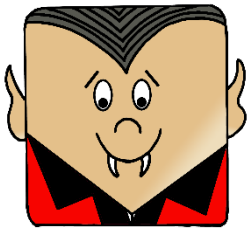

The price of a bag of vampire teeth decreased from $2.25 to $1.69 once Halloween was over. By how much did the price decrease?

7

©Jennifer Findley www.JenniferFindley.com

THE DAY AFTER HALLOWEEN MATH

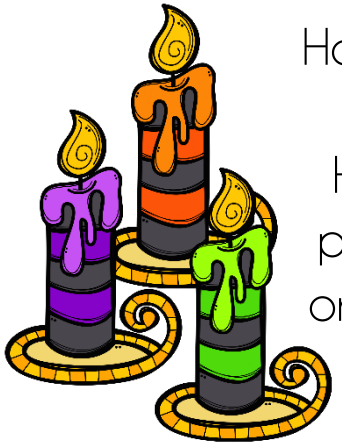

Halloween candles are on sale for half off the day after Halloween. If the discounted price is $4, how much was the original price of the Halloween candles?

8

©Jennifer Findley www.JenniferFindley.com

THE DAY AFTER HALLOWEEN MATH

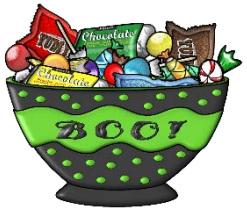

On November 1, the day after Halloween, all of the grocery stores put the Halloween candy on sale for half off. If a bag of mixed candy bars normally sold for $5.00, how much will it cost on sale?

9

©Jennifer Findley www.JenniferFindley.com

THE DAY AFTER HALLOWEEN MATH

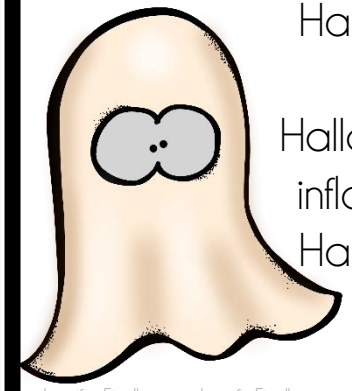

The local craft store put all the Halloween decorations on sale the day after Halloween. Every Halloween decoration is half off. If the inflatable ghost was $30.00 before Halloween, how much will it cost the day after Halloween?

10

©Jennifer Findley www.JenniferFindley.com

THE DAY AFTER HALLOWEEN MATH

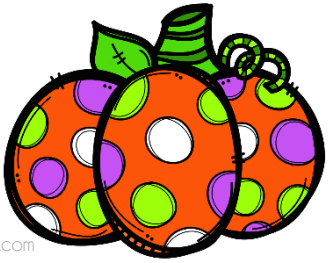

The price of decorated pumpkins drops from $15.00 by $13.00. What is the sale price of the decorated pumpkins?

11

©Jennifer Findley www.JenniferFindley.com

THE DAY AFTER HALLOWEEN MATH

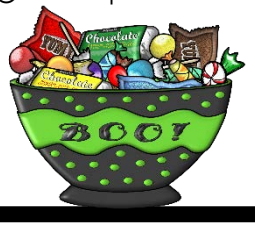

Milosh had a great Halloween party, but he has some candy left over that he wants to share with his 4 cousins. He counts 32 pieces of candy. How much candy will each of his cousins have in their bags if they all get equal amounts?

12

©Jennifer Findley www.JenniferFindley.com

THE DAY AFTER HALLOWEEN MATH

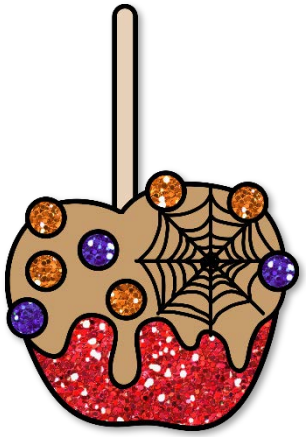

After Halloween, Mrs. Templeton wants to give her 5 grandchildren her leftover candy apples. If she has 10 candy apples left, how many will each grandchild get?

13

©Jennifer Findley www.JenniferFindley.com

THE DAY AFTER HALLOWEEN MATH

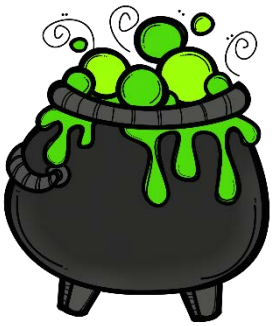

Now that Halloween is over, Simon needs to store his 12 spooky cauldrons. He wants to equally store them on 4 shelves in a cabinet. How many spooky cauldrons will be on each shelf?

14

©Jennifer Findley www.JenniferFindley.com

THE DAY AFTER HALLOWEEN MATH

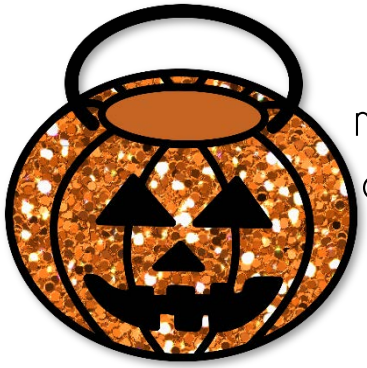

The day after Halloween, all the Halloween pails are marked down to $1.00. If the discount is half-off, what was the original price of the pails?

15

©Jennifer Findley www.JenniferFindley.com

THE DAY AFTER HALLOWEEN MATH

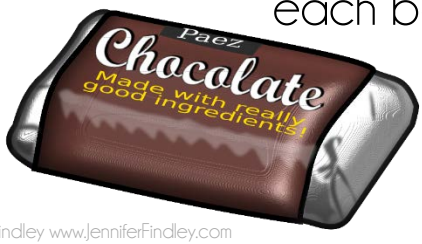

After trick-or-treating, Philip realizes he has 22 candy bars. He wants to split them equally into 2 bags. How many pieces of candy will go in each bag?

16

©Jennifer Findley www.JenniferFindley.com

THE DAY AFTER HALLOWEEN MATH

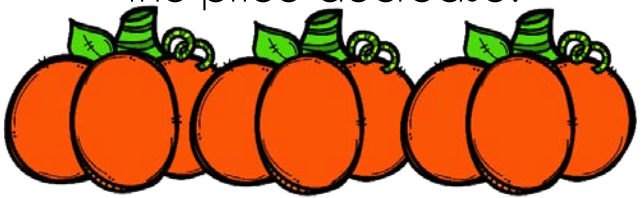

The pumpkins sitting outside Harvey's Grocery have been marked down from $0.50 a pound to $0.25 a pound. By how much did the price decrease?

17

©Jennifer Findley www.JenniferFindley.com

THE DAY AFTER HALLOWEEN MATH

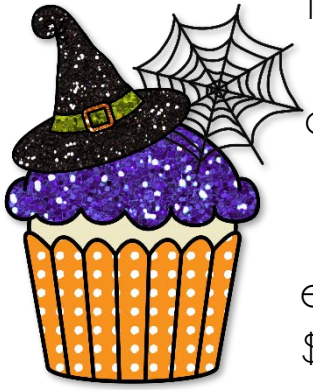

The Sweet Tooth Bakery has their Halloween cupcakes on sale now that Halloween is over. Originally, the cupcakes sold for $1.25 each. Now each cupcake is $0.50. What is the decrease in price?

18

©Jennifer Findley www.JenniferFindley.com

THE DAY AFTER HALLOWEEN MATH

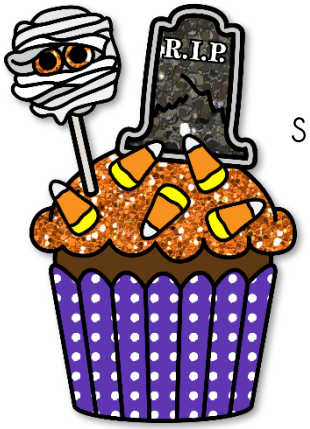

The price of Halloween sprinkles decreases from $8 per kg to $6.40 per kg after Halloween. What is the decrease in price?

19

©Jennifer Findley www.JenniferFindley.com

THE DAY AFTER HALLOWEEN MATH

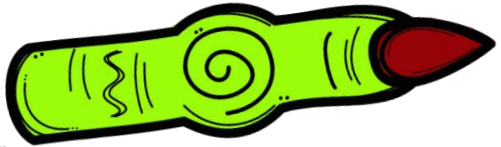

Mrs. Jinx gave each of her 5th graders a plastic witch's finger. Once Halloween was over, she realized she had 6 witches' fingers left over. If she splits the fingers equally among her 3 nieces, how many fingers will each niece get?

20

©Jennifer Findley www.JenniferFindley.com

THE DAY AFTER HALLOWEEN MATH

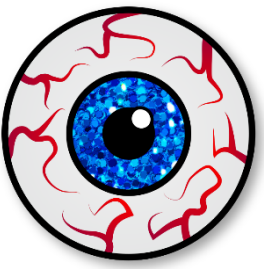

After Halloween, Mr. Klug realized he had 48 monster bubble gum eyballs left. He wants to give these to his 8 piano students. How many pieces of monster eyeball bubble gum will each piano student receive?

21

©Jennifer Findley www.JenniferFindley.com

THE DAY AFTER HALLOWEEN MATH

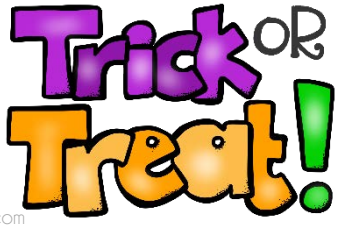

Kristen needs to store her Halloween T-shirts now that the season is over. She has 6 T-shirts and has 2 boxes to store them in. How many T-shirts will be in each box?

22

©Jennifer Findley www.JenniferFindley.com

THE DAY AFTER HALLOWEEN MATH

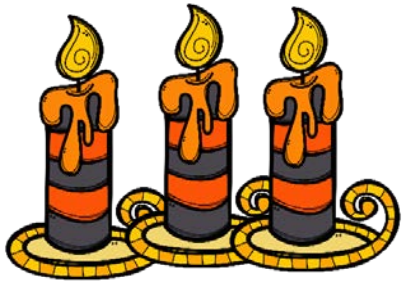

The Halloween candles were discounted by $8. The original price, before Halloween, was $15.99. What is the new discounted price?

23

©Jennifer Findley www.JenniferFindley.com

THE DAY AFTER HALLOWEEN MATH

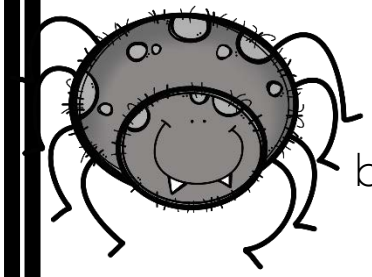

After the Halloween dance at school was over, D'Anne needed to count the fake spiders and store them in boxes of 8 spiders each. She counted 24 spiders. How many boxes will she need to store all of the spiders?

24

©Jennifer Findley www.JenniferFindley.com

THE DAY AFTER HALLOWEEN MATH

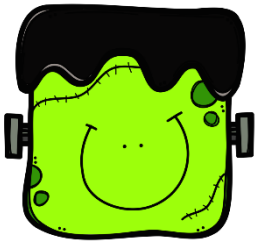

After Halloween, the price of Halloween masks was discounted to $5.45. If the original price of the masks was $9.25, what was the discount amount?

25

©Jennifer Findley www.JenniferFindley.com

THE DAY AFTER HALLOWEEN MATH

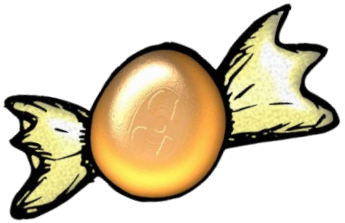

The day after Halloween, Mrs. Fernandez bought 3 bags of discounted candy. Each bag contained 25 pieces of candy. How many pieces of candy did Mrs. Fernandez buy in all?

26

©Jennifer Findley www.JenniferFindley.com

THE DAY AFTER HALLOWEEN MATH

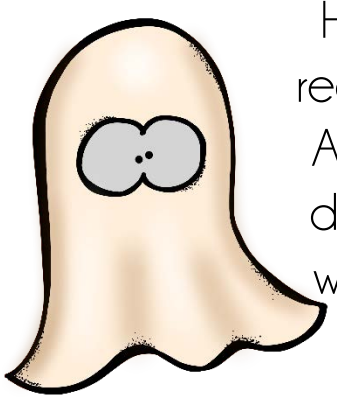

Halloween costumes are regularly priced at $17.99. After Halloween the price dropped by $8.63. What was the sale price for the costumes?

27

©Jennifer Findley www.JenniferFindley.com

THE DAY AFTER HALLOWEEN MATH

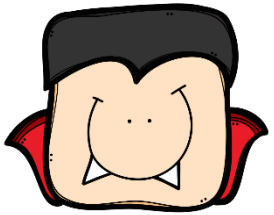

Marco decided to purchase his costume for next year while it was discounted. The costume was on sale for $10. This price was half-off the normal price. What was the costume's normal price?

28

©Jennifer Findley www.JenniferFindley.com

THE DAY AFTER HALLOWEEN TASK CARDS

Name: _____ Date: _____

#	Answer	#	Answer
1		15	
2		16	
3		17	
4		18	
5		19	
6		20	
7		21	
8		22	
9		23	
10		24	
11		25	
12		26	
13		27	
14		28	

The Day After Halloween Task Cards Answer Key

#	Answer
1	$2
2	$0.54
3	$5.36
4	$6
5	9 pieces of candy
6	36 pieces of candy
7	$0.56
8	$8
9	$2.50
10	$15
11	$2
12	8 pieces of candy
13	2 candy apples
14	3 spooky cauldrons

#	Answer
15	$2
16	11 candy bars
17	$0.25 or half off/50% off
18	$0.75
19	$1.60
20	2 fingers
21	6 pieces
22	3 T- shirts
23	$7.99
24	3 boxes
25	$3.80
26	75 pieces of candy
27	$9.36
28	$20

This resource was created by Jennifer Findley. It may be printed and photocopied for single classroom use. It may not be put on the Internet, sold, or distributed in any form. Check out my store for more resources that are common core aligned.

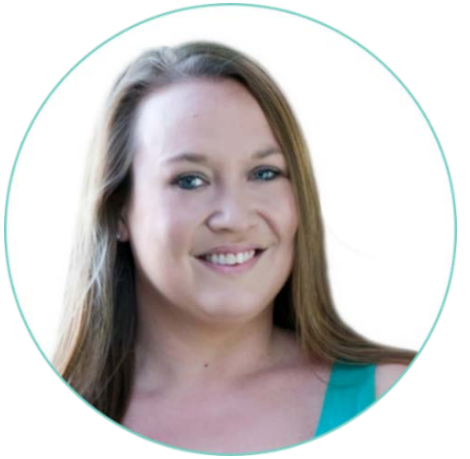

Follow my blog for updates and freebies.

www.JenniferFindley.com

Thanks!
Jennifer Findley

Paez Art Design
CREATIVE Clips KRISTA WALLDEN
GLITTER meets glue designs Stellar Graphics & Teaching Materials
ag fonts Commercial Use License
KG Fonts
EduClips www.edu-clips.com